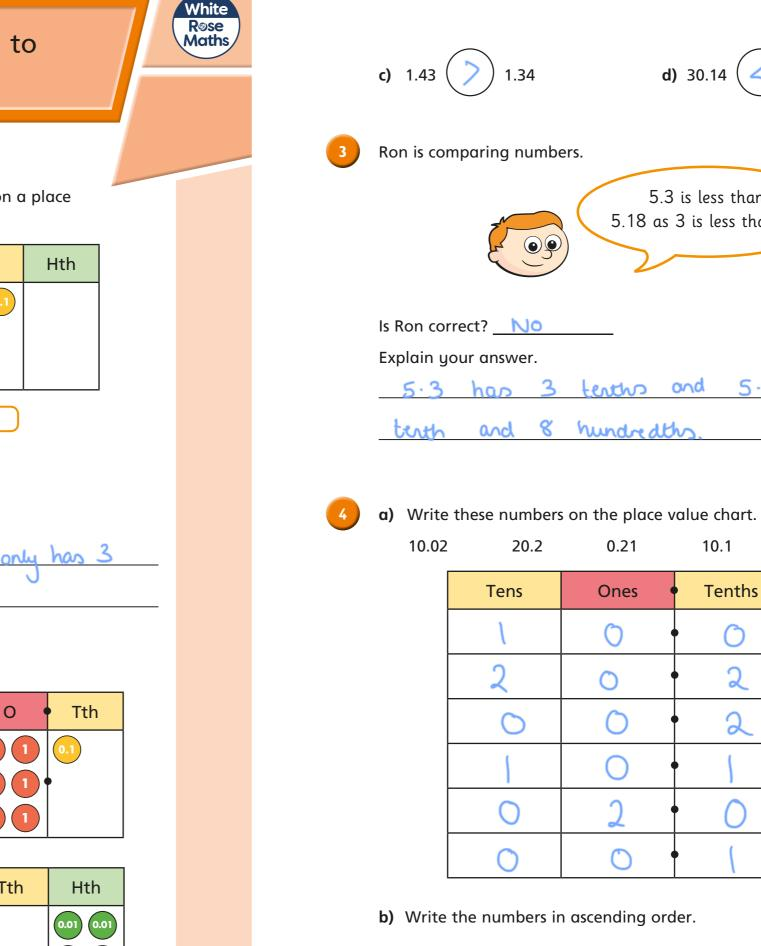
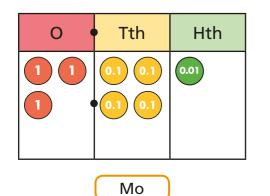
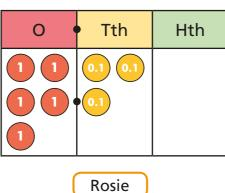
## Compare and order any number up to one billion



Mo and Rosie each use 8 counters to make a number on a place value chart.





0.0

0.01

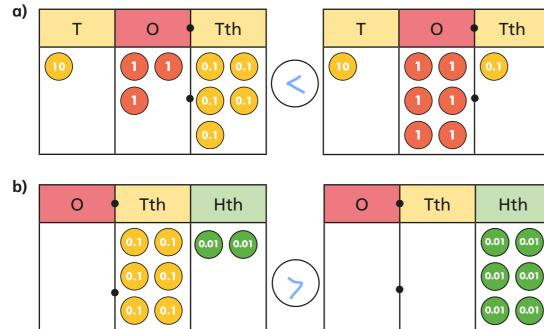
Who has made the greatest number? <u><u>Rose</u></u>

Explain how you know.

Her number has 5 ones and Mo's only has 3



Write < or > to compare the numbers.



<b>d)</b> 30.14 31.4	
5.3 is less than 5.18 as 3 is less than 18	
the ond 5.18 only has 1 ndredths.	

0.21

Ones

0

0

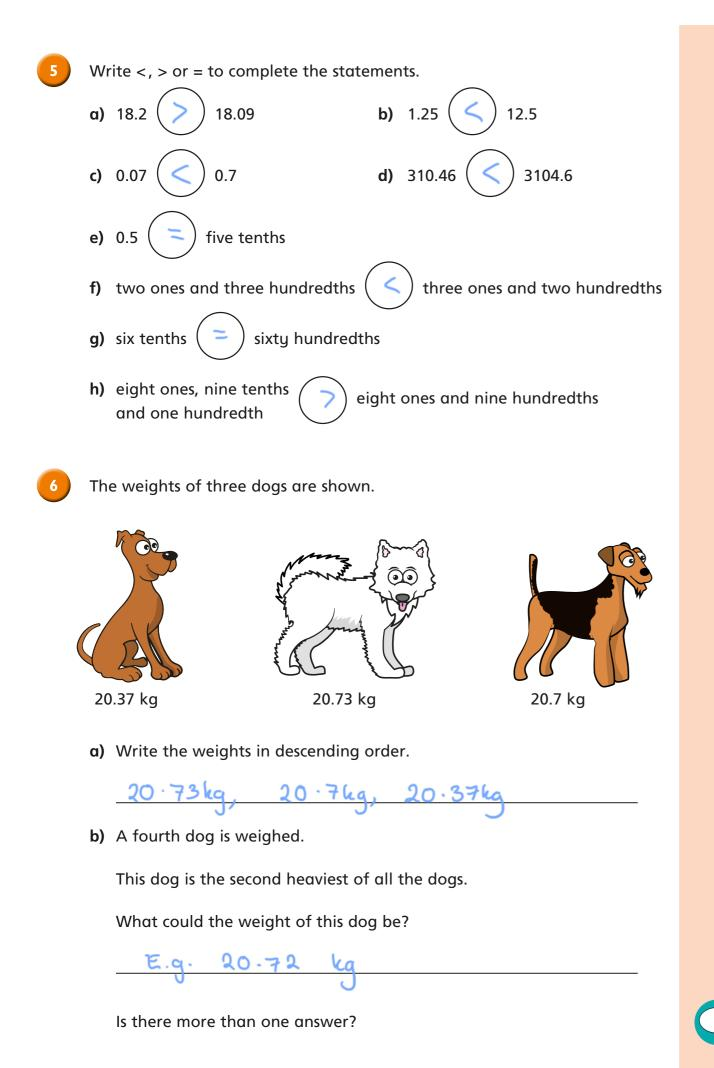
()

()

 $\bigcirc$ 

	10.1	2.01 0	.12
	Tenths	Hundredths	
	0	Q	
	2	0	
•	2		
		0	
	0	1	
	• (	2	

0.12, 0.21, 2.01, 10.02, 10.1, 20.2



7	Write the numbers in ascending orc					
	<b>a)</b> 4.5	5	45			
		0-45	(	0 · 504		
	<b>b)</b> 13	0.9 km	135	5 km	1,	
	l	30·9km	1	132.5	lon	
8	Circle	all the va	lues that	t are less	than	
					•••••	
	(	0.37	0.45	8	tenths	
9	Write	the missir	ng digits	to make	the st	
	<b>a)</b> 5.8	8 > 5. <u>7</u> 8			b	
	2					
	5.8	8 < 5. <u></u> 8				
	How r	many ans	wers can	you find	d for e	
10	Fill in	the missir	ng digits	so that t	he nu	
		0.9 <u>7</u>	0.98	3	1. 0	
		many ans		-		
	Vari	ious a	Nower	avail	able	
	Comp	are answe	ers with o	a partne	r.	

er.	
0.45 0.504	
<u>4·5 45</u>	
1,039.5 km 132.5 km	
135km 1,039.5km	
n four-tenths.	
hs 1.1 0.099	
statements correct.	
<b>b)</b> 3 <u>2.6</u> < 32.64	
3 <u>2.7</u> > 32.64	
• each?	C
numbers are in ascending order.	C
<u> </u>	
l,	
	C

