Use equivalence to add and subtract decimals and fractions

1

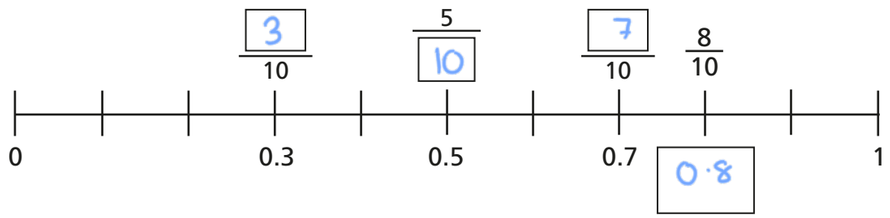

a) Fill in the boxes on the number line.

b) Work out the calculations.

Give your answers as decimals.

You could use the number line to help you.

$\frac{3}{10} + 0.5 =$ 0·8 $\quad 1 - \frac{8}{10} =$ 0·2 $\quad \frac{7}{10} + 0.3 =$ 1

2

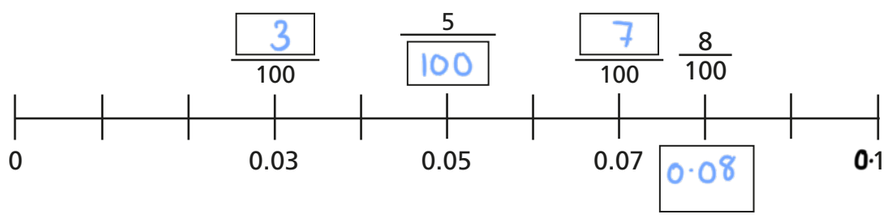

a) Fill in the boxes on the number line.

b) Work out the calculations. Give your answers as decimals.

$0.05 + \frac{3}{100} =$ 0·08 $\quad 0.1 - \frac{8}{100} =$ 0·02

3

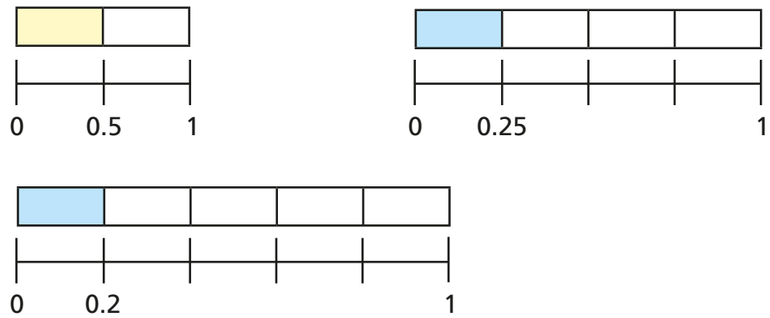

Here are some bar models drawn above number lines.

a) Write each decimal as a fraction. You could use the bar models to help you.

0.5 = $\frac{1}{2}$ $\quad$ 0.25 = $\frac{1}{4}$ $\quad$ 0.2 = $\frac{1}{5}$

b) Use the number lines and your answers to part a) to work out the calculations.

Give your answers as decimals.

$0.1 + \frac{1}{2} =$ 0·6 $\quad \frac{1}{5} + 0.5 =$ 0·7 $\quad 0.90 - \frac{1}{4} =$ 0·65

4 **a)** Work out $0.3 + \frac{3}{5}$

Give your answer as a decimal.

0·9

b) Work out $\frac{1}{6} + 0.75$

Give your answer as a fraction.

$\frac{11}{12}$

© White Rose Maths 2019

5

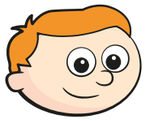

Ron and Whitney are working out the calculation $\frac{3}{4} - 0.2$

I am going to start by converting $\frac{3}{4}$ to a decimal.

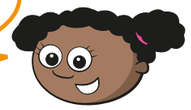

I am going to convert 0.2 to a fraction.

Ron's method

$\frac{3}{4} = 0.75$

$0.75 - 0.2 = 0.73$

Whitney's method

$0.2 = \frac{1}{5}$

$\frac{3}{4} - \frac{1}{5} = \frac{15}{20} - \frac{4}{20} = \frac{11}{20}$

a) What mistake has Ron made?

He has subtracted 2 hundredths not 2 tenths.

b) Convert Whitney's answer to a decimal. 0·55

6 Work out the calculations. Give your answers as decimals.

a) $0.6 - \frac{1}{2}$ 0·1

b) $0.7 - \frac{1}{5}$ 0·5

c) $0.65 - \frac{1}{4}$ 0·4

d) $\frac{9}{10} - 0.25$ 0·65

Did you convert the fraction to a decimal before or after doing the calculation? Compare methods with a partner.

7

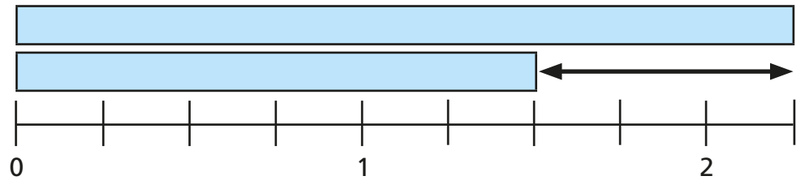

Here is a representation of a calculation.

Which of these is **not** the calculation shown? Circle your answer.

$\frac{9}{4} - 1.5$ $2.1 - 1\frac{1}{2}$ $2.25 - \frac{3}{2}$ $2\frac{5}{20} - 1.50$

8 The same digit is missing from each box.

Which digits would give a terminating answer?

e.g. $0.\boxed{2} + \frac{1}{\boxed{2}}$

Can you explain why some digits don't give a terminating decimal?

© White Rose Maths 2019