Understand and use the union of sets

1

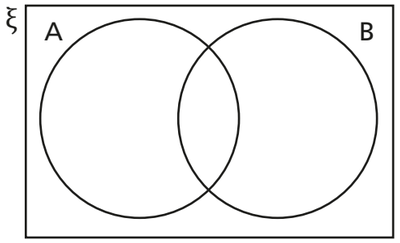

Here are two sets: A and B.

a) Shade the region that represents A ∪ B.

b) Describe what A ∪ B means.

_____

_____

2 Shade the regions that represent A ∪ B.

a)

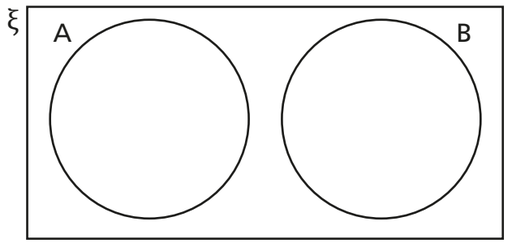

b)

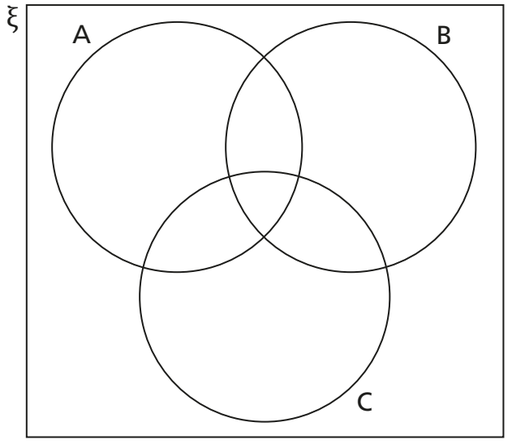

3 **a)**

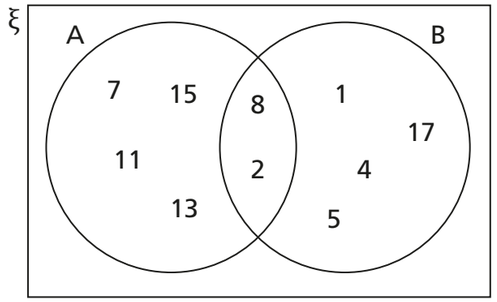

Write the elements of A ∪ B.

_____

_____

b)

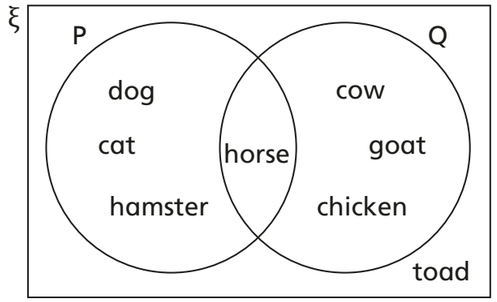

Write the element of P ∪ Q.

_____

_____

4 Shade the regions.

a) A ∪ B

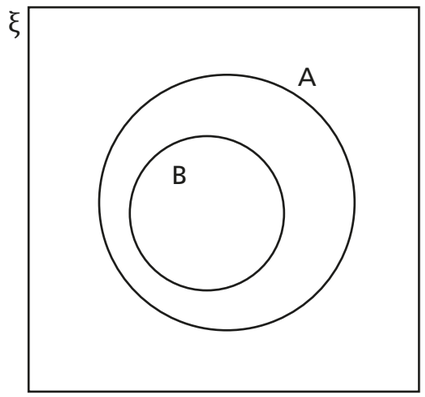

b) A ∩ B

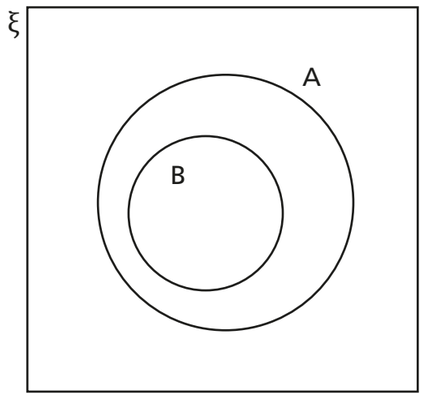

© White Rose Maths 2020

5 A is the set of children who went to a theme park on a school trip.

B is the set of children who went to a museum on a school trip.

A = {Whitney, Filip, Rosie, Ron, Nijah, Brett, Amir}

B = {Eva, Ron, Kim, Tom, Filip, Huan, Amir, Mo}

a) List the elements of A ∪ B.

_____

_____

b) The teacher says that A ∪ B is the children who went to both the theme park and the museum.

Explain why the teacher is incorrect.

_____

_____

6

A ∩ B = {–2, 3, 8, 11}

A ∪ B = {–2, –1, 1, 3, 5, 8, 10, 11, 15}

Draw a possible Venn diagram to represent A and B.

Compare your diagram to a partner's.

What is the same and what is different?

7

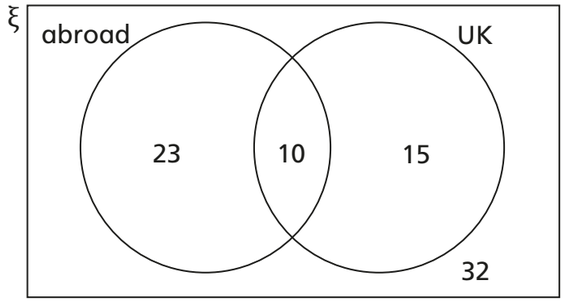

80 families were asked if they went on holiday abroad or in the UK.

a) How many families went on holiday abroad? ☐

b) How many families went on holiday either abroad or in the UK? ☐

c) How many families went on holiday abroad and in the UK? ☐

8

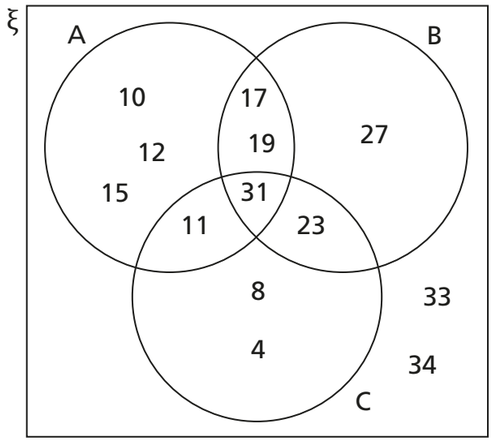

Here are three sets: A, B and C.

List the elements of:

a) A ∪ B = {_____}

b) A ∪ C = {_____}

c) B ∪ C = {_____}

d) A ∪ B ∪ C = {_____}

e) (A ∩ B) ∪ C = {_____}

f) (A ∪ B) ∩ C = {_____}

© White Rose Maths 2020